2 STATISTICS

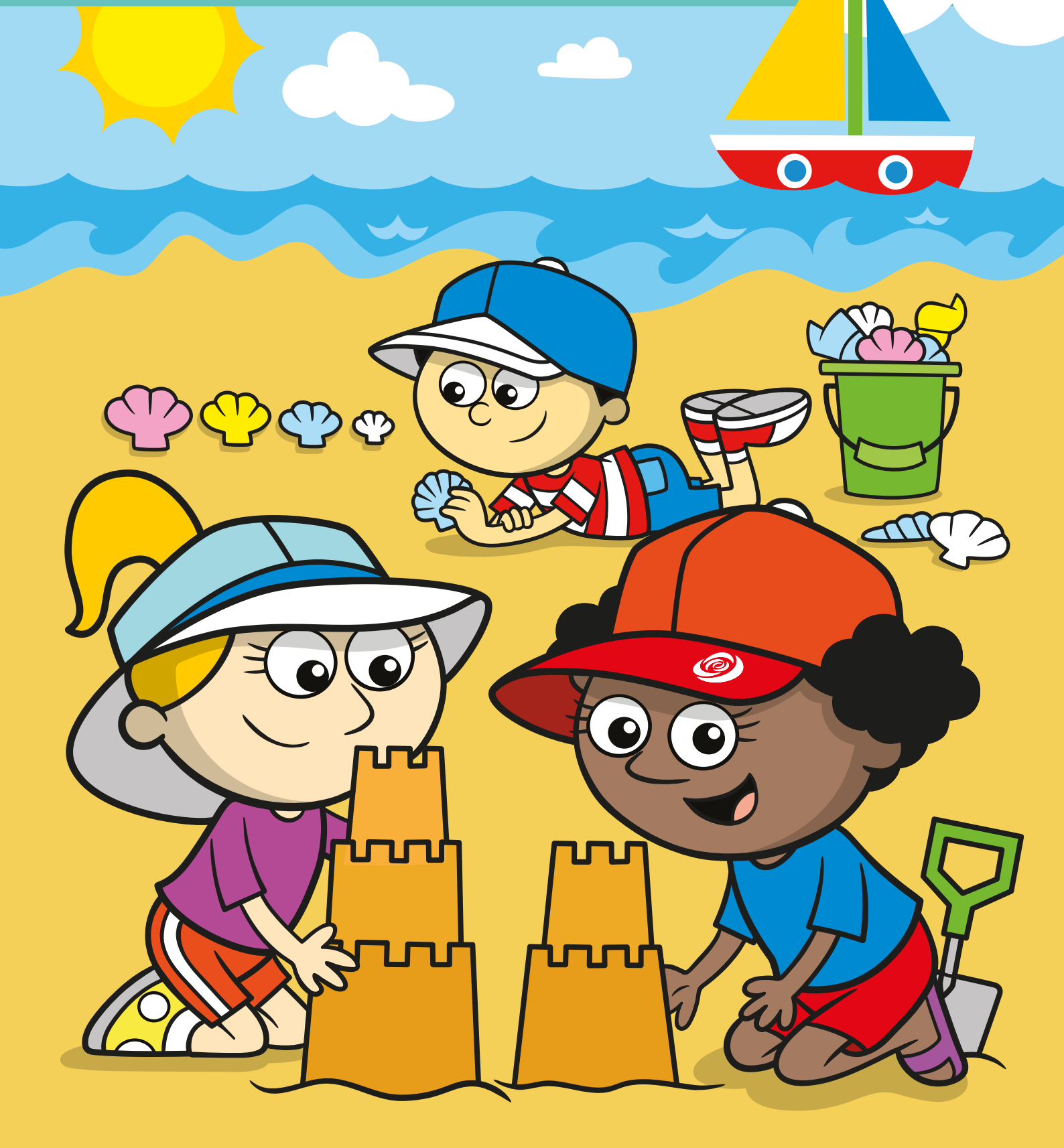

From White Rose Maths schemes for Year 2 Spring Term

BLOCK 2 - STATISTICS

1 Rosie draws a tally chart for the hair colour of the children in her class.

Hair colour	Tally	Number
brown	卌 卌 IIII	
blonde		8
black	卌 I	6
red	II	2

How many children have brown hair?

☐ children

Complete the tally for children with blonde hair.

How many children are in Rosie's class?

☐ children

© White Rose Maths 2020

2 The children in class 2 have a competition.

They count how many balls go through a hoop in 1 minute.

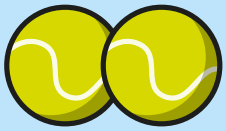

The block diagram shows the results.

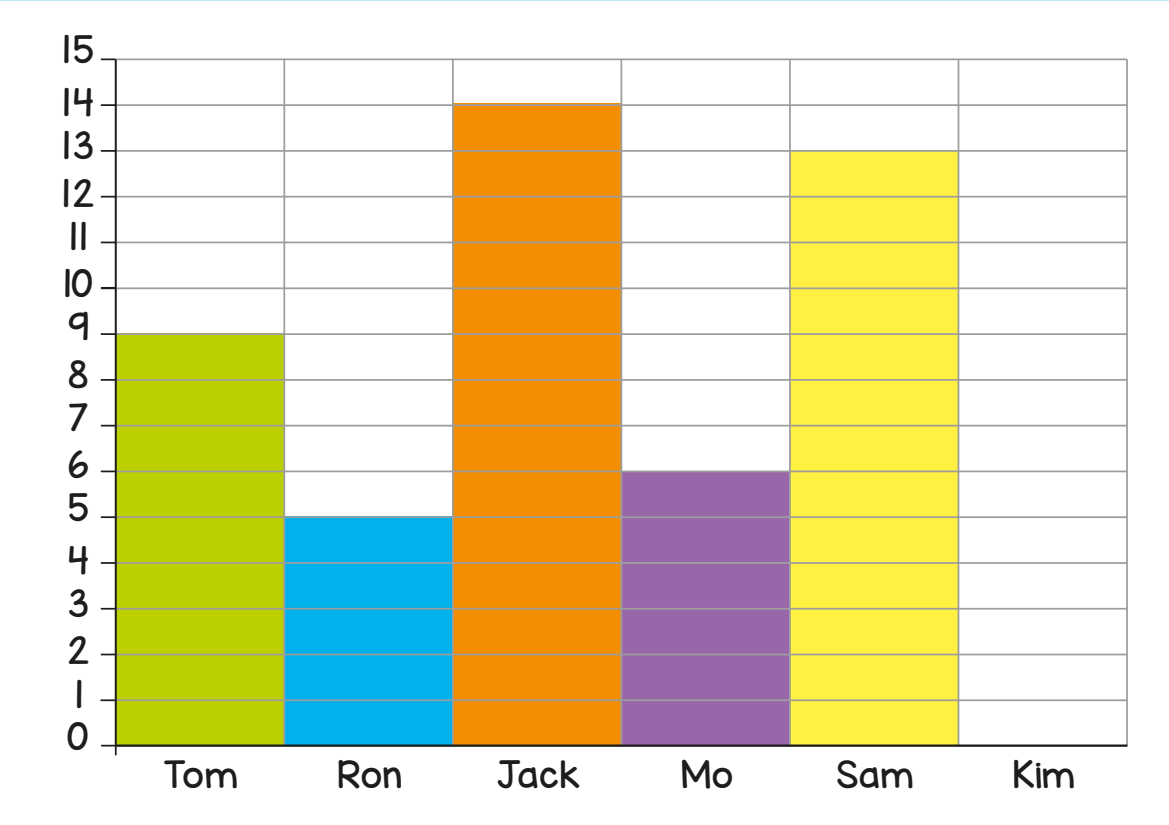

Who gets the fewest balls through the hoop? _____

How many more balls does Jack get through the hoop than Ron?

Kim gets 6 balls through the hoop.

Show this information on the diagram.

© White Rose Maths 2020

3 The pictogram shows how much money 4 children have in their money boxes.

Child	Money
Teddy	● ● ● ● ●
Jack	● ● ● ●
Eva	● ●
Dora	● ● ● ● ● ● ●

Each ● represents £5

How much money does Teddy have?

How much more money does Dora have than Jack?

If Eva spends £2, how much money does she have left?

© White Rose Maths 2020

4 The pictogram shows how many eggs some chickens lay each day.

Day	Number of eggs
Monday	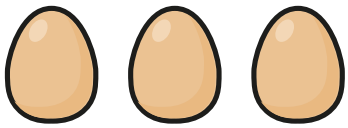
Tuesday	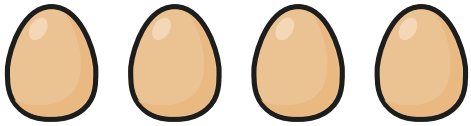
Wednesday	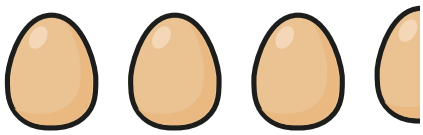
Thursday	
Friday	

Each 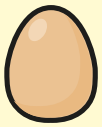 represents 2 eggs.

On Thursday, the chickens lay 4 eggs.

On Friday, the chickens lay three more eggs than they do on Thursday.

Complete the pictogram.

© White Rose Maths 2020

Answers

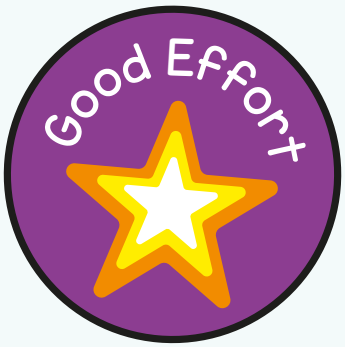

1. 14 children

Hair colour	Tally	Number
brown	卌 卌 IIII	14
blonde	卌 III	8
black	卌 I	6
red	II	2

30 children

2. Ron

9

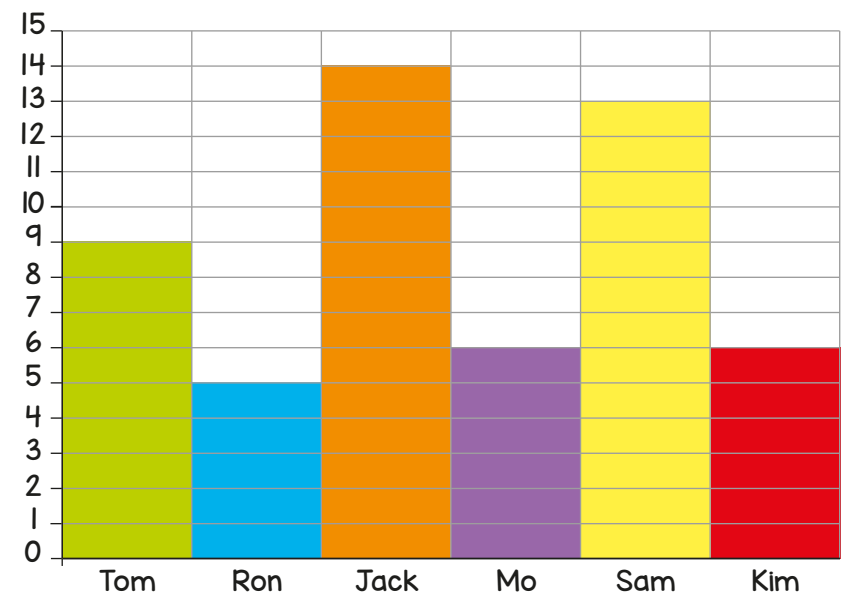

© White Rose Maths 2020

3 £25
£15
£8

4

Day	Number of eggs
Monday	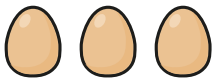
Tuesday	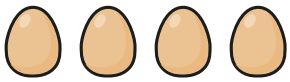
Wednesday	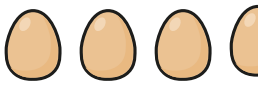
Thursday	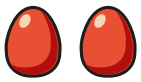
Friday	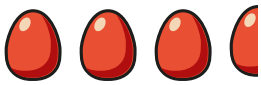

© White Rose Maths 2020