1 MULTIPLICATION AND DIVISION

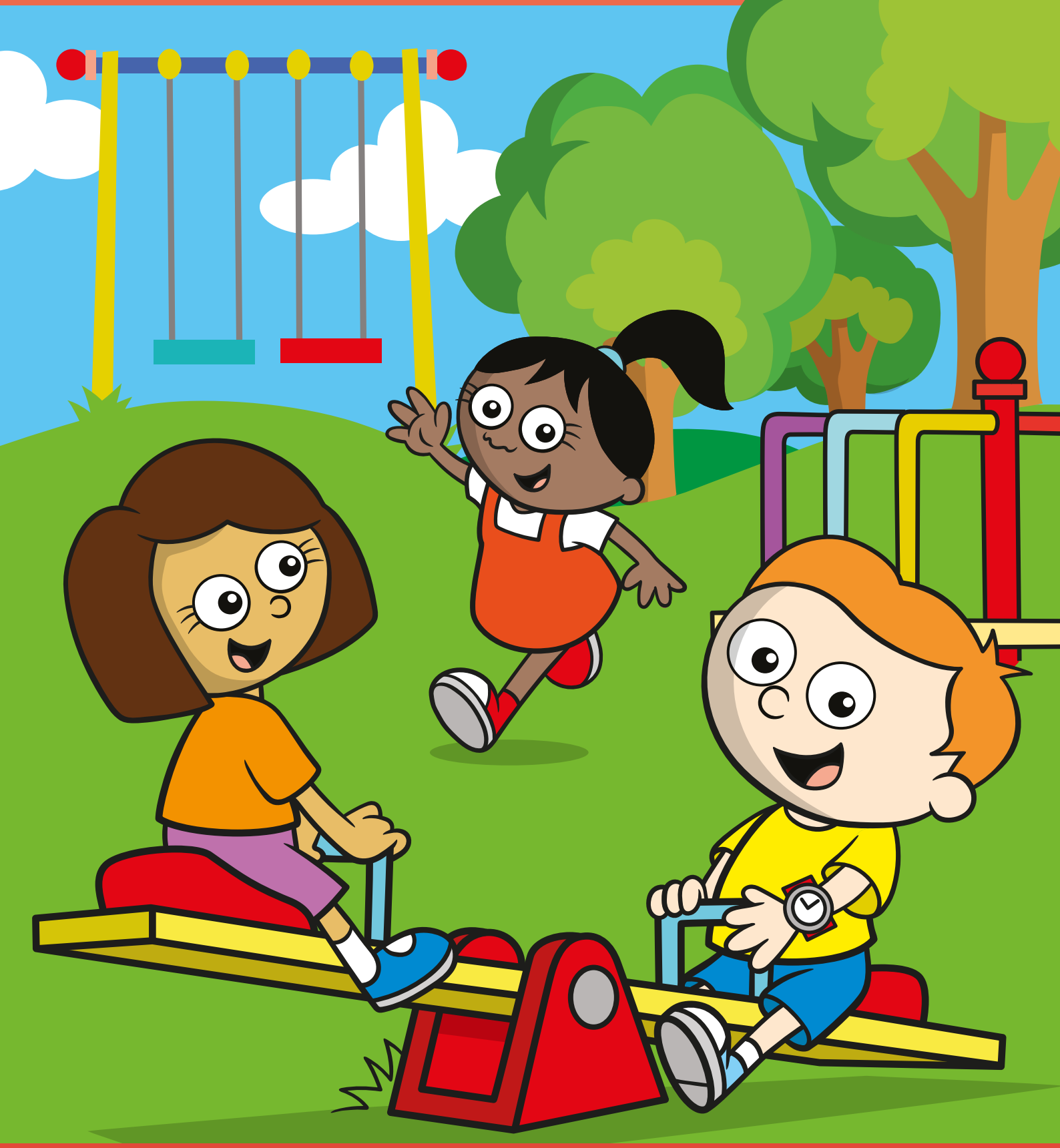

From White Rose Maths schemes for Year 1 Summer Term

BLOCK 1 - MULTIPLICATION AND DIVISION

1 Are the groups equal or unequal?

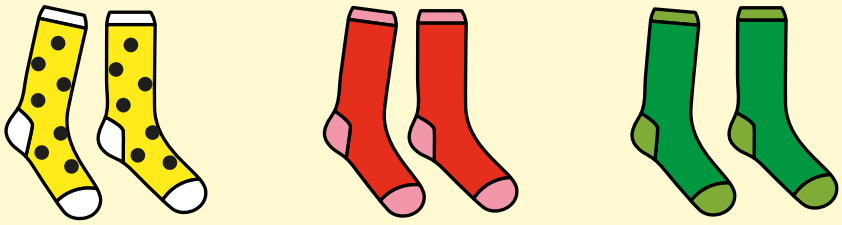

equal/unequal

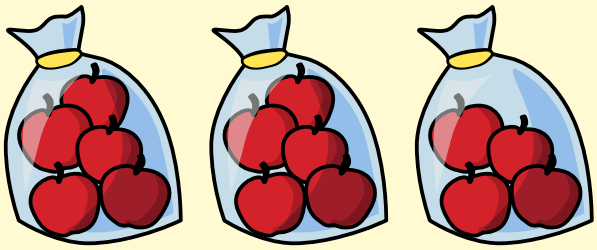

equal/unequal

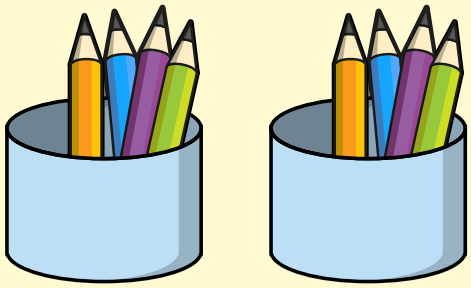

equal/unequal

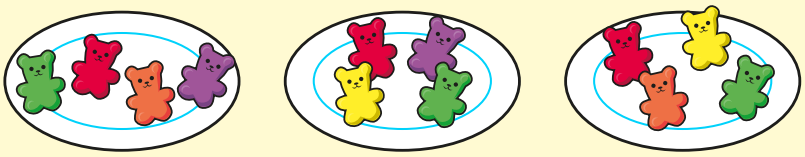

equal/unequal

© White Rose Maths 2020

2 How many fingers are there altogether?

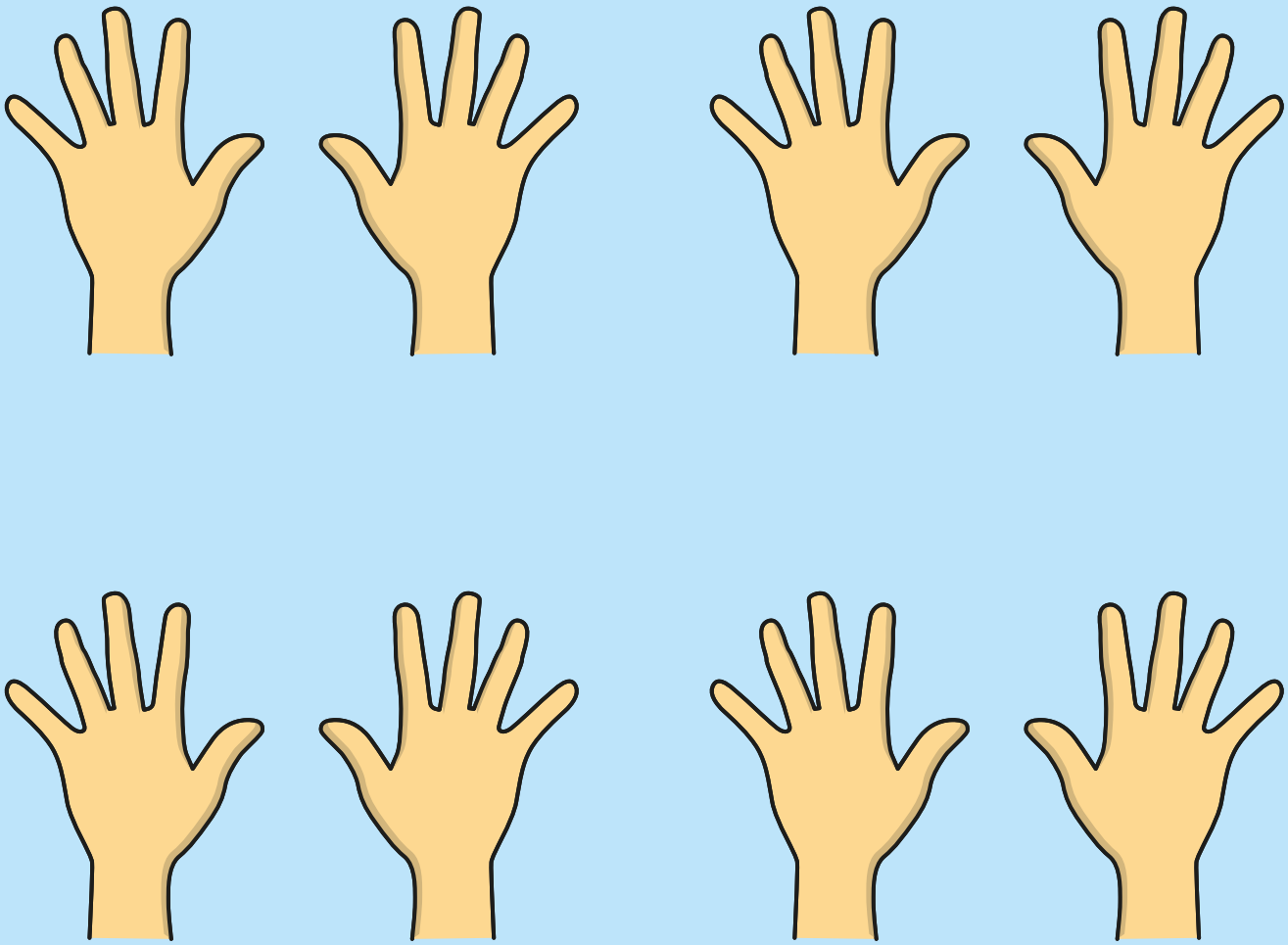

There are ☐ fingers altogether.

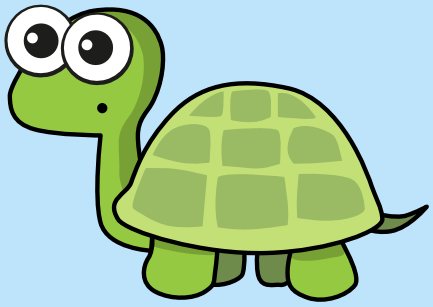

© White Rose Maths 2020

3 Ron has 6 cookies.

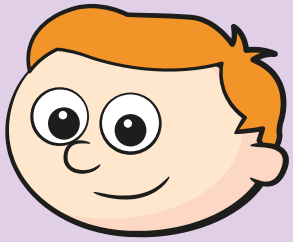

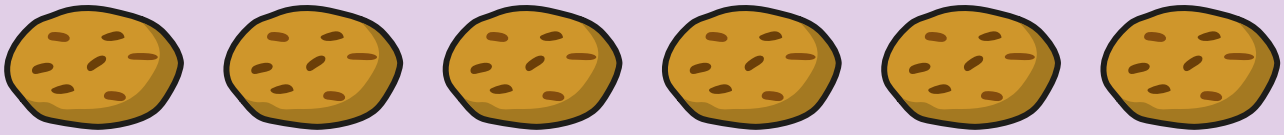

He shares them equally between 2 plates.

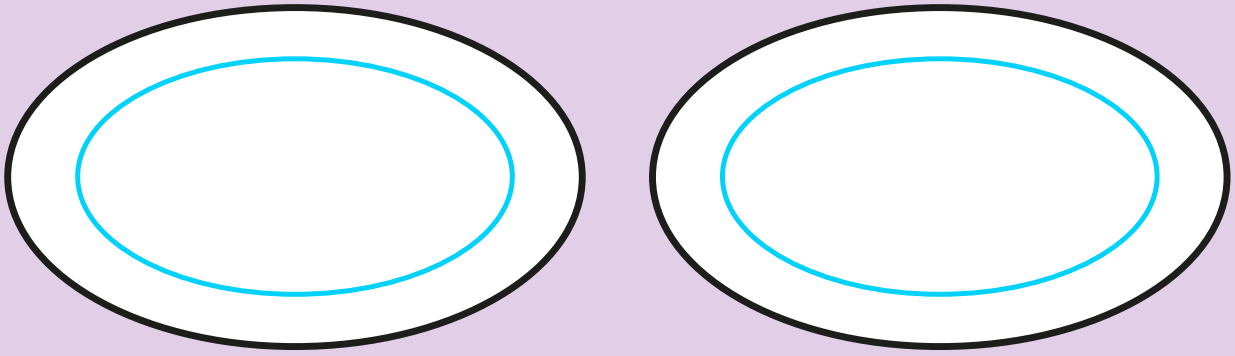

How many cookies will there be on each plate?

There will be ☐ cookies on each plate.

© White Rose Maths 2020

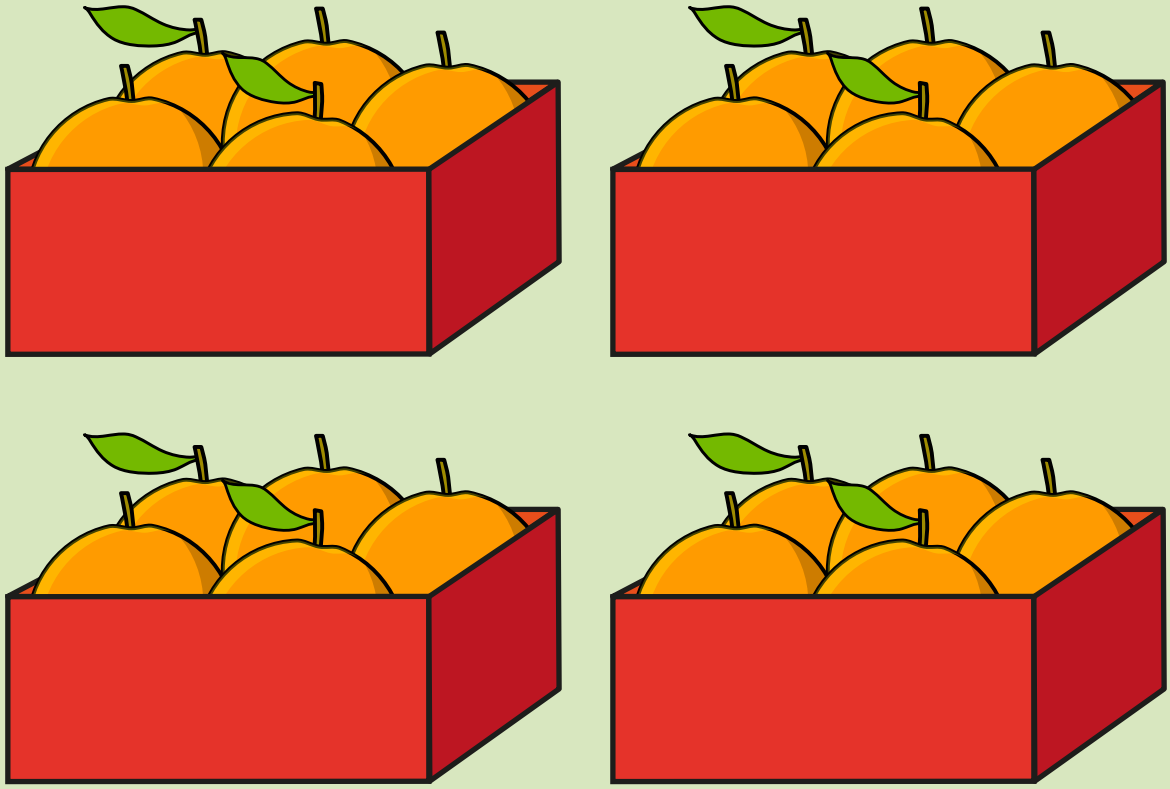

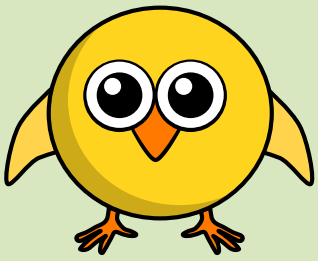

4 Complete the sentences.

There are ☐ oranges in each box.

There are ☐ boxes of ☐ oranges.

There are ☐ oranges altogether.

© White Rose Maths 2020

5

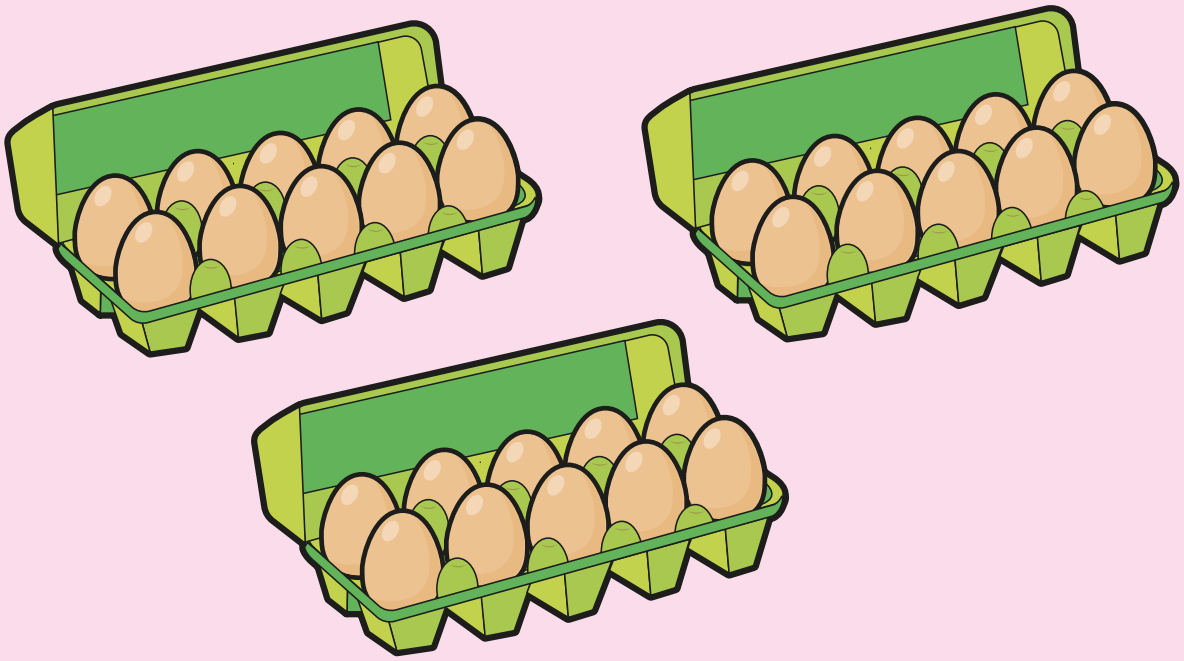

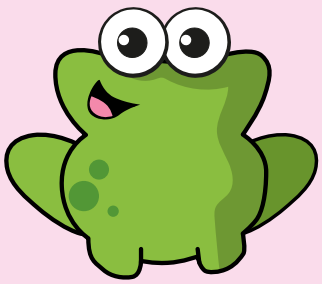

How many eggs are there altogether?
Complete the sentences.

There are ☐ eggs in each box.

There are ☐ boxes of ☐ eggs.

There are ☐ eggs altogether.

© White Rose Maths 2020

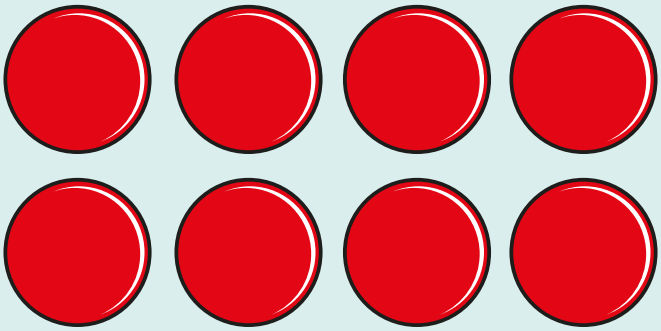

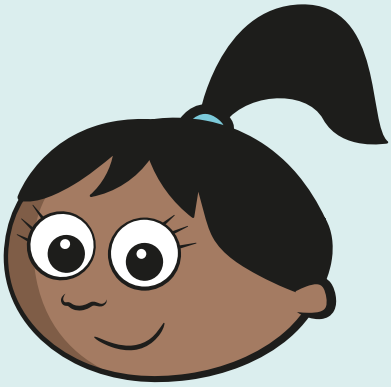

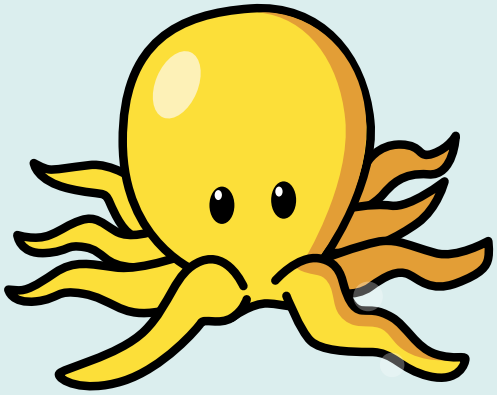

6 Sam makes an array with counters.

Fill in the numbers to describe the array.

☐ + ☐ = ☐

☐ + ☐ + ☐ + ☐ = ☐

© White Rose Maths 2020

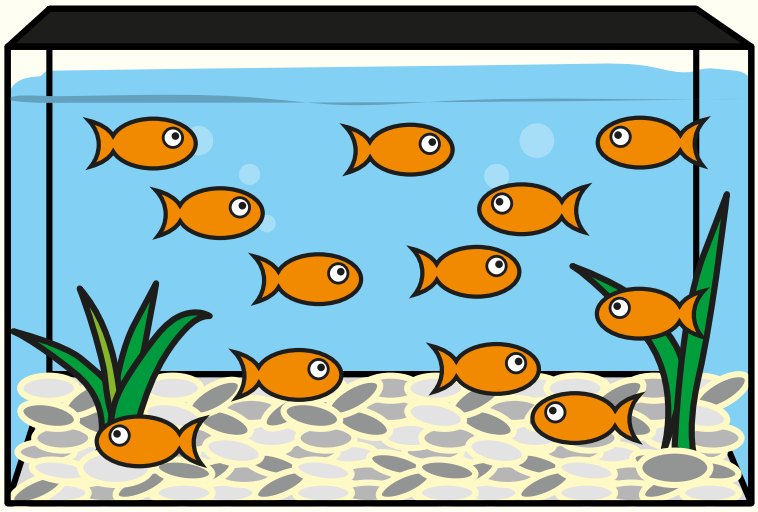

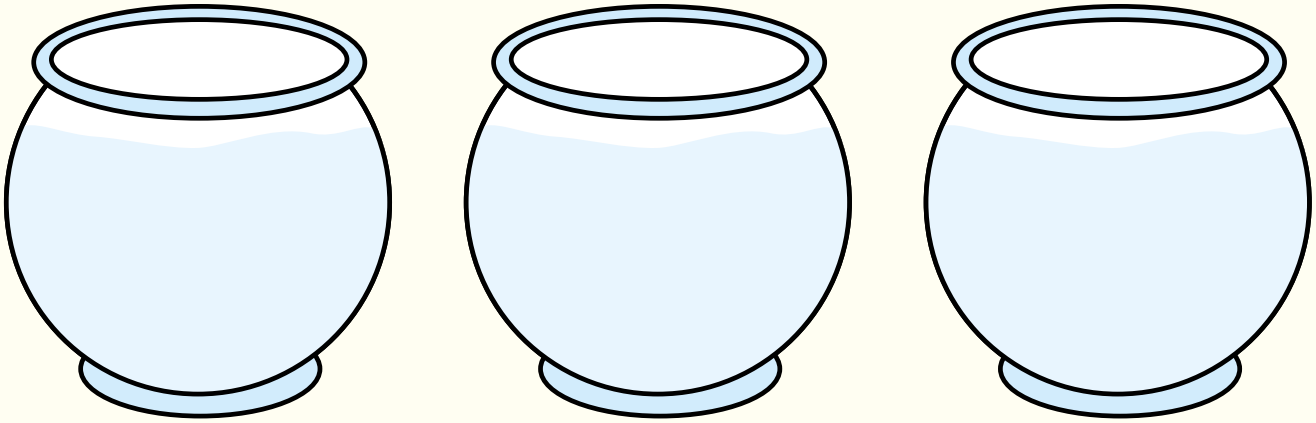

7 Kim has 12 fish in a tank.

She shares the fish equally into 3 bowls.

How many fish are there in each bowl?

There are ☐ fish in each bowl.

© White Rose Maths 2020

Answers

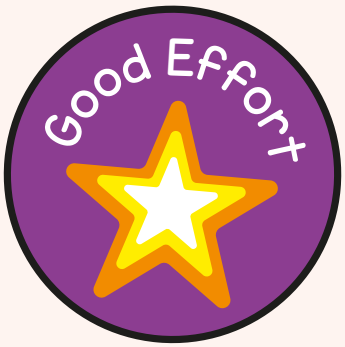

1. equal/unequal
   equal/unequal
   equal/unequal
   equal/unequal
2. There are 40 fingers altogether.
3. There will be 3 cookies on each plate.
4. There are 5 oranges in each box.
   There are 4 boxes of 5 oranges.
   There are 20 oranges altogether.
5. There are 10 eggs in each box.
   There are 3 boxes of 10 eggs.
   There are 30 eggs altogether.
6. 4 + 4 = 8
   2 + 2 + 2 + 2 = 8
7.

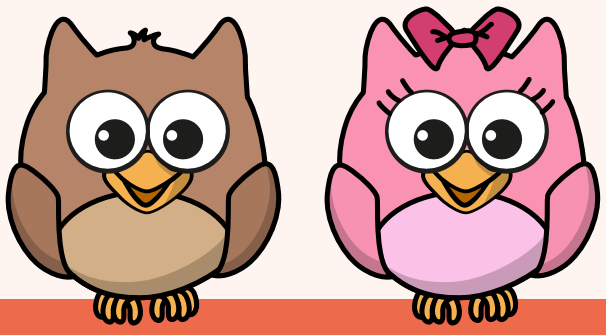

There are 4 fish in each bowl.

© White Rose Maths 2020